St. Mary's Kindergarten, Diamond Park

Class: L.K.G. Lotus Session: 2021-2022

Date: 15.02.2022 Worksheet: 33

Sub: Maths

Topic: Write in words						
91-						
89-						
77-						
99-						
83-						
70-						

Topic: Write the missing numbers

		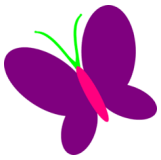	151			
			_____			
			153			
			_____			
			_____			
			156			
			_____			
			_____			
			_____			
			160	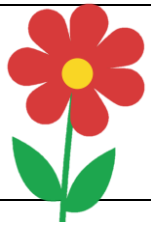		

Topic: Count and write the number of the shapes

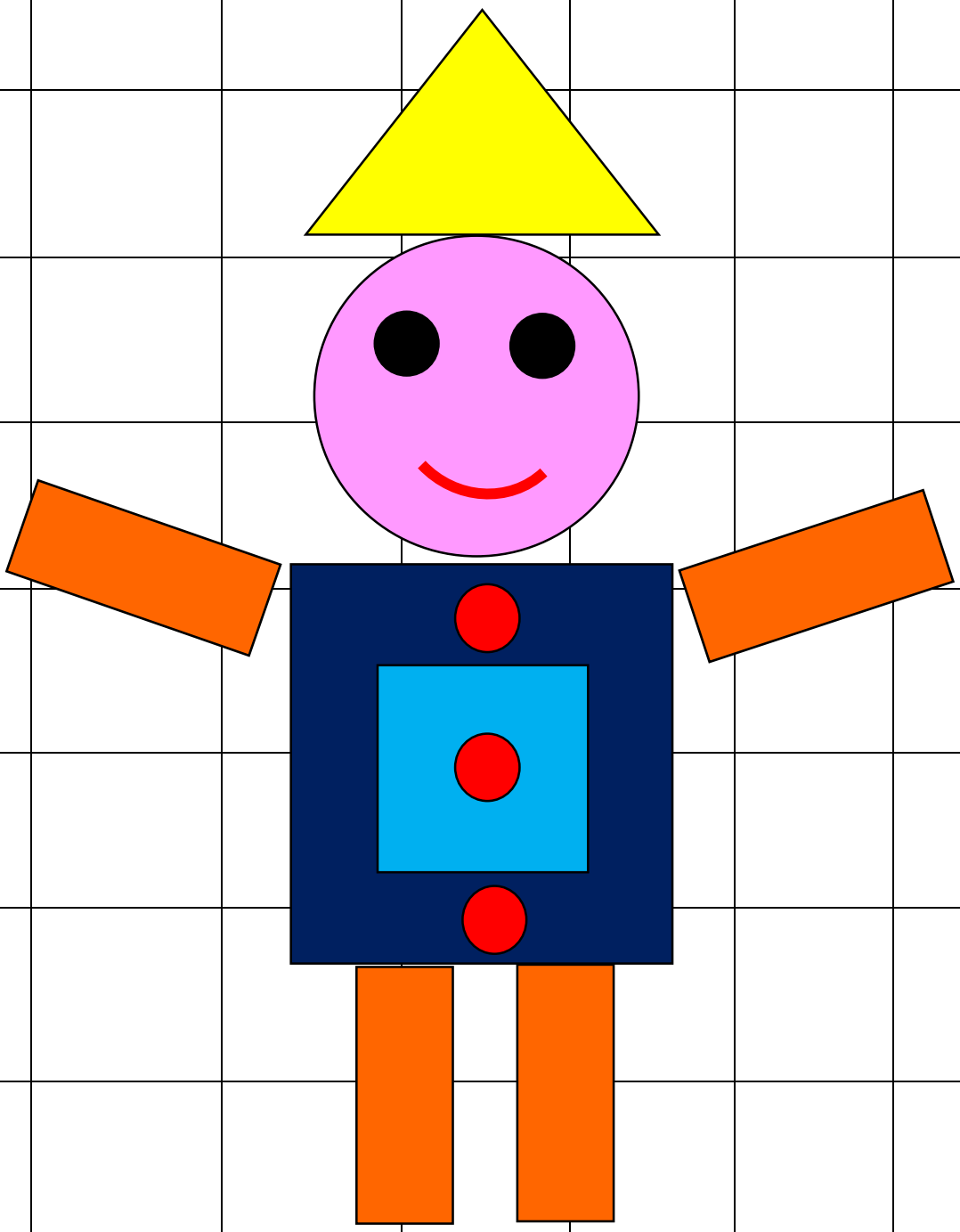

No. of triangle-_____

No. of rectangle-_____

No. of circle-_____

No. of square-_____

Topic: Solve the following problems

T	O			T	O	
	3				1	
+	6			+	4	
T	O			T	O	
	3				9	
-	1			-	6	